How Much More?

Count the coins then draw the coins needed to make the amounts.

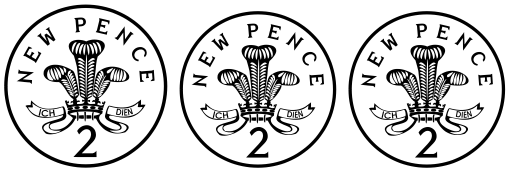

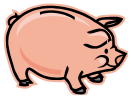

15p

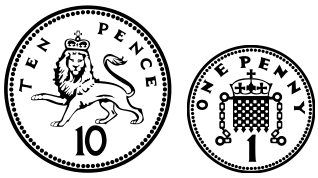

20p

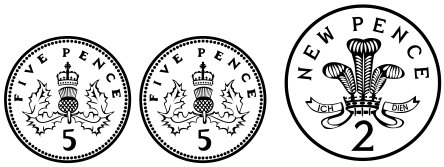

25p

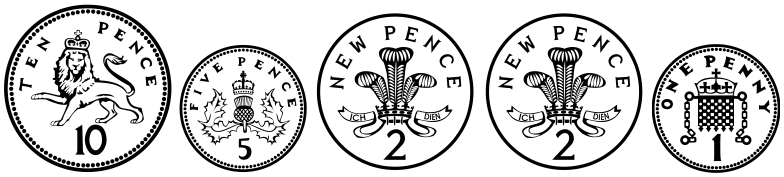

27p

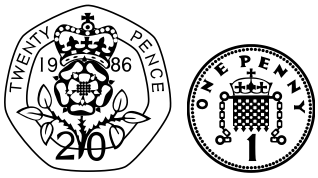

34p

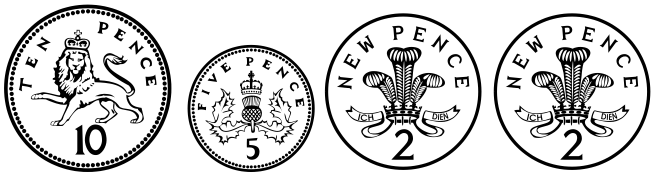

38p

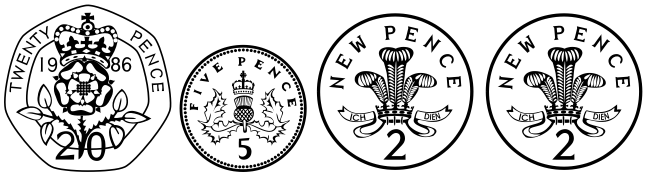

45p