Y4 – Summer – Block 4 – Step 1 – Interpret charts Answers

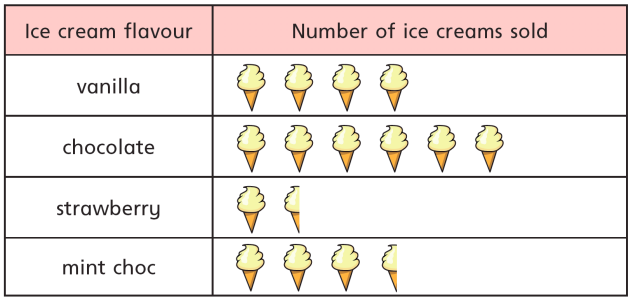

Question	Answer
1	a) 8 b) She has counted the number of pictures of ice creams on the pictogram, but each picture represents 2 ice creams. c) 12 d) 3 e)

Ice cream flavour	Number of ice creams sold
vanilla	
chocolate	
strawberry	
mint choc	

2

a)

Country	Number of children visiting
Spain	8
France	6
USA	1
UK	11
Italy	0

b)

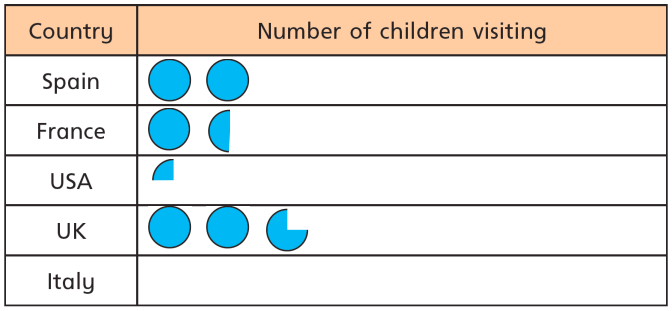

Country	Number of children visiting
Spain	
France	
USA	
UK	
Italy	

3

chart C

There are 14 blue, 10 green, 2 yellow and 6 pink. If each division on the vertical axis is equal to 2 counters, then the columns in chart C show these numbers.

4

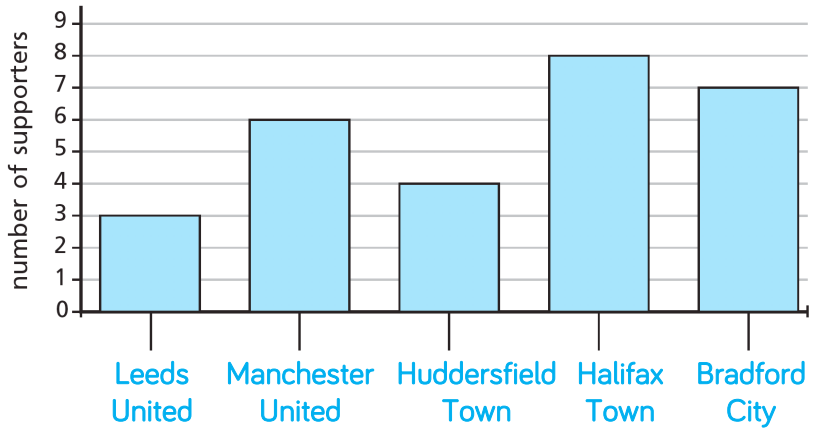

Y4 – Summer – Block 4 – Step 1 – Interpret charts Answers (continued)

Question	Answer
5	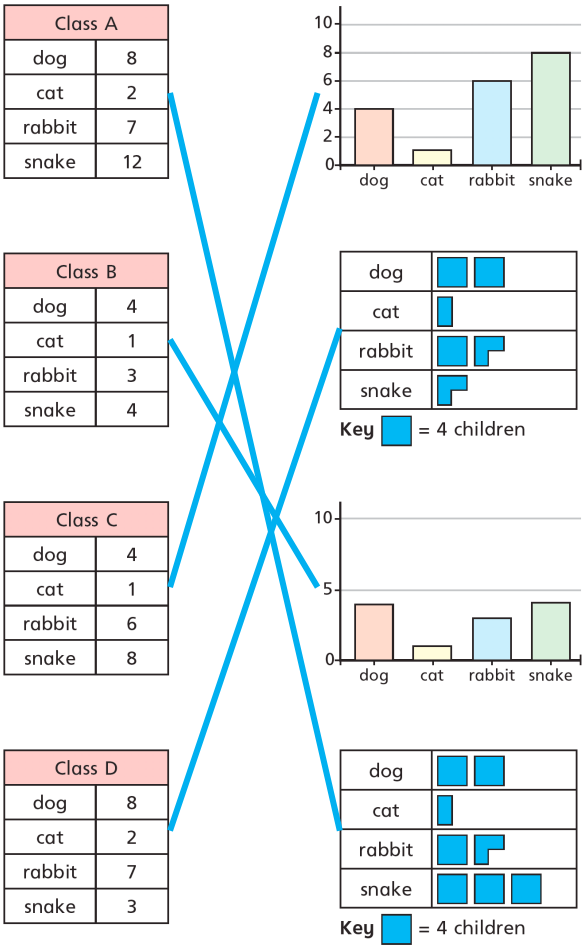

Class A	
dog	8
cat	2
rabbit	7
snake	12

Class B	
dog	4
cat	1
rabbit	3
snake	4

Class C	
dog	4
cat	1
rabbit	6
snake	8

Class D	
dog	8
cat	2
rabbit	7
snake	3