# Complete and Incomplete Circuits

Create the circuits in the pictures and test to see if they are complete (bulb will light) or incomplete (bulb will not light).

| Circuit | Complete or Incomplete? |
|---|---|
| 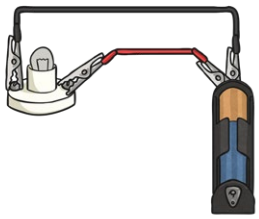 | |
| 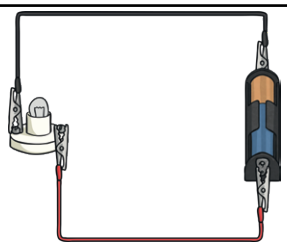 | |
| 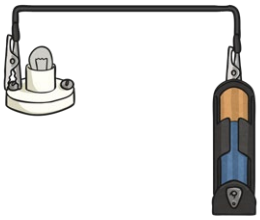 | |
| 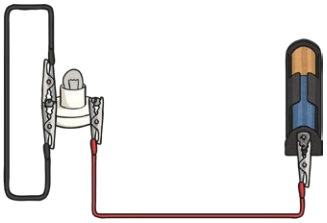 | |

What is the difference between the complete and incomplete circuits?