Name _____

Draw and write each time.

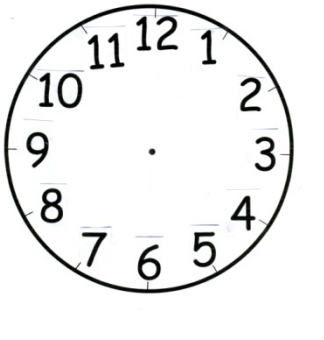

_____

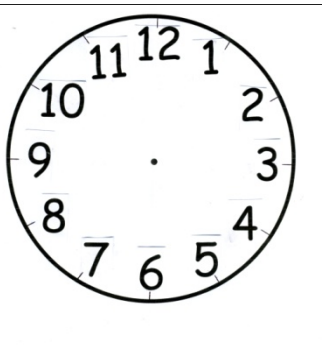

_____

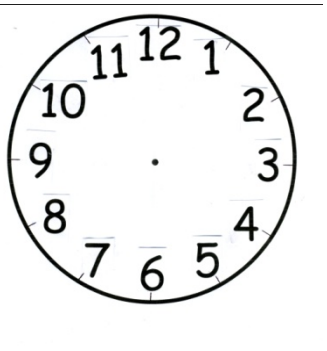

_____

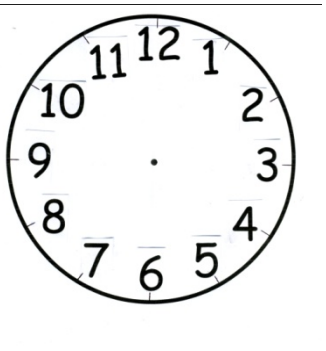

_____

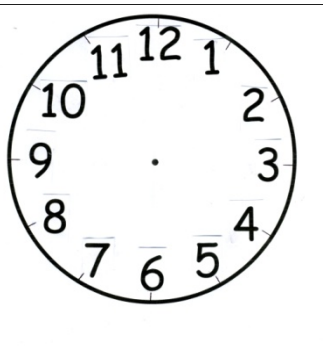

_____

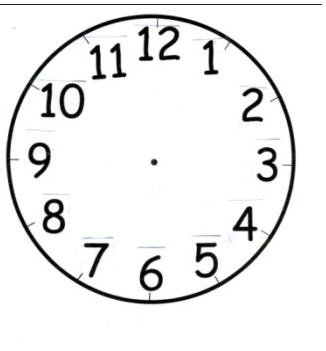

_____

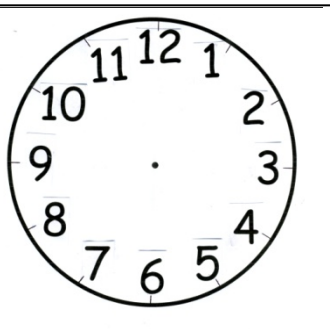

_____

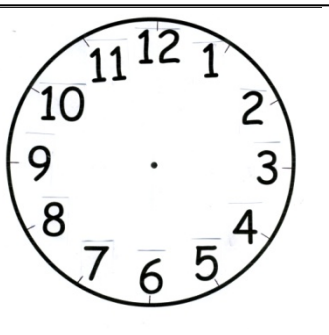

_____

Name _____

Colour the clock that matches the time.

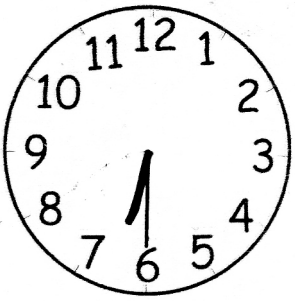

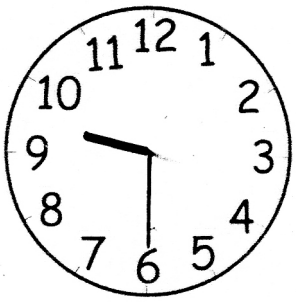

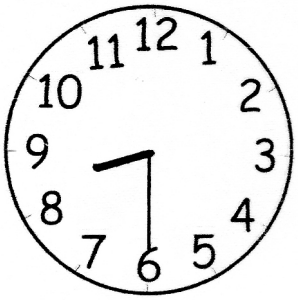

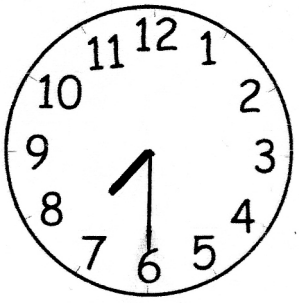

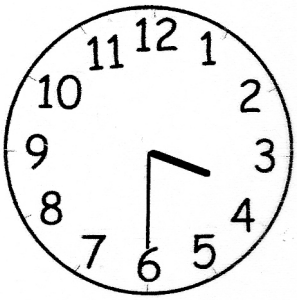

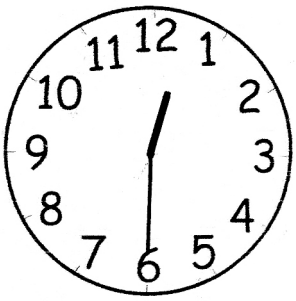

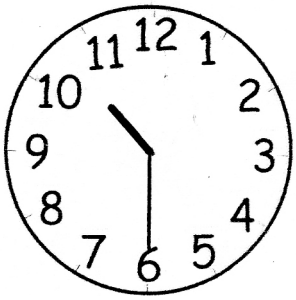

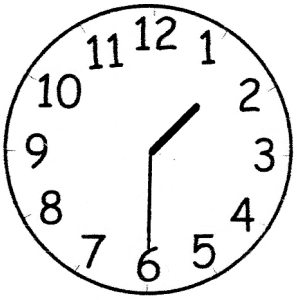

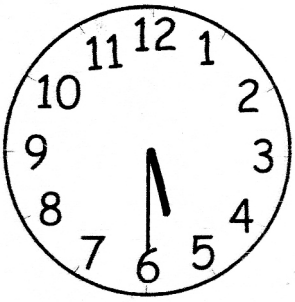

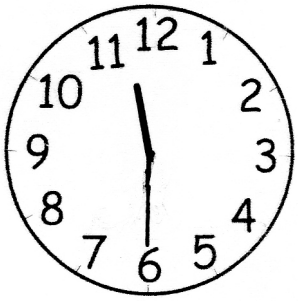

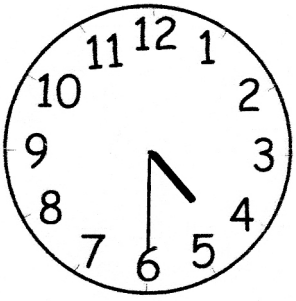

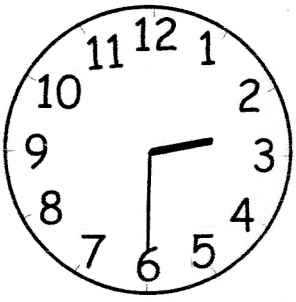

half past one

half past two

half past three

half past four

half past five

half past six

half past seven

half past eight

half past nine

half past ten

half past eleven

half past twelve

Name _____

Write each time.

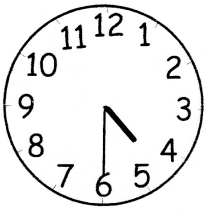

_____

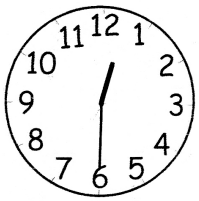

_____

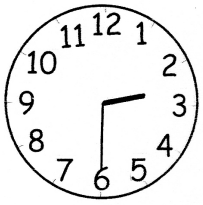

_____

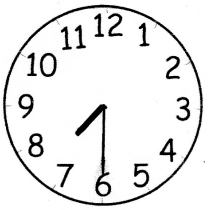

_____

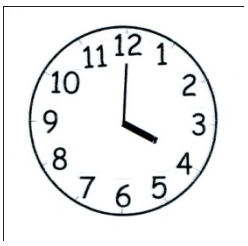

_____

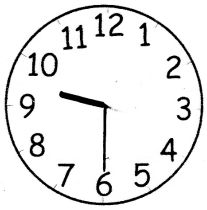

_____

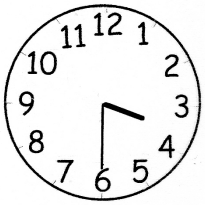

_____

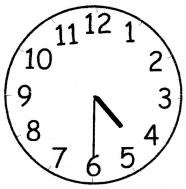

_____

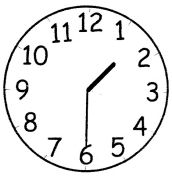

_____

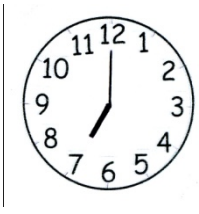

_____