Find $\frac{1}{2}$ of shapes.

Colour 1 half of these shapes.

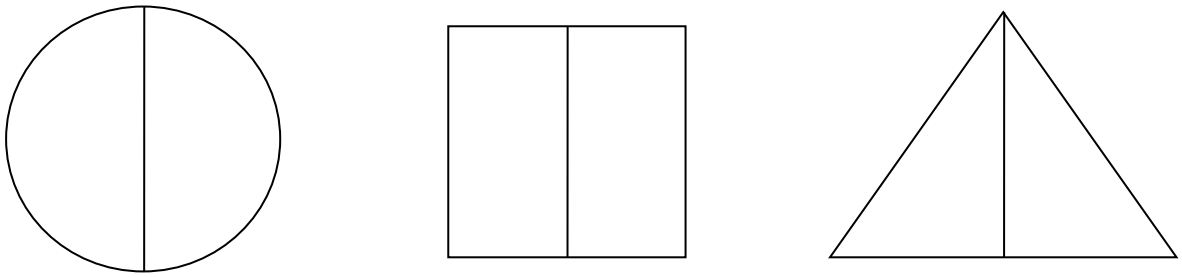

Label the shapes **whole**, **half** or **quarters**.

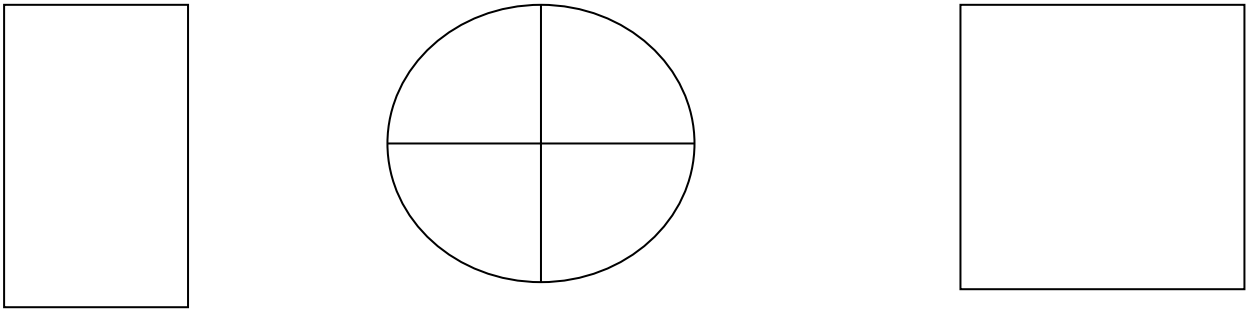

_____ _____ _____

Use a ruler to show **half** of the shapes below.

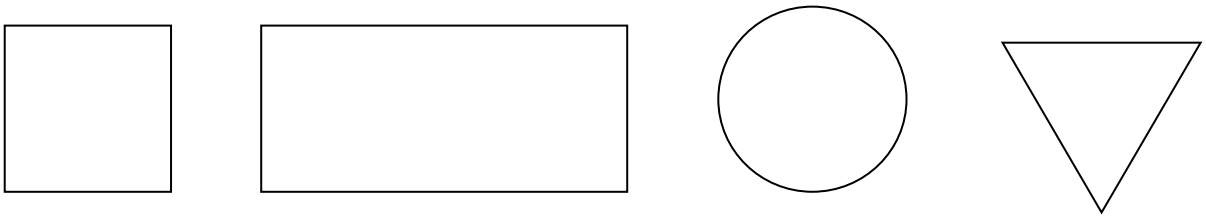

Tick which shapes have been split into 2 equal halves.

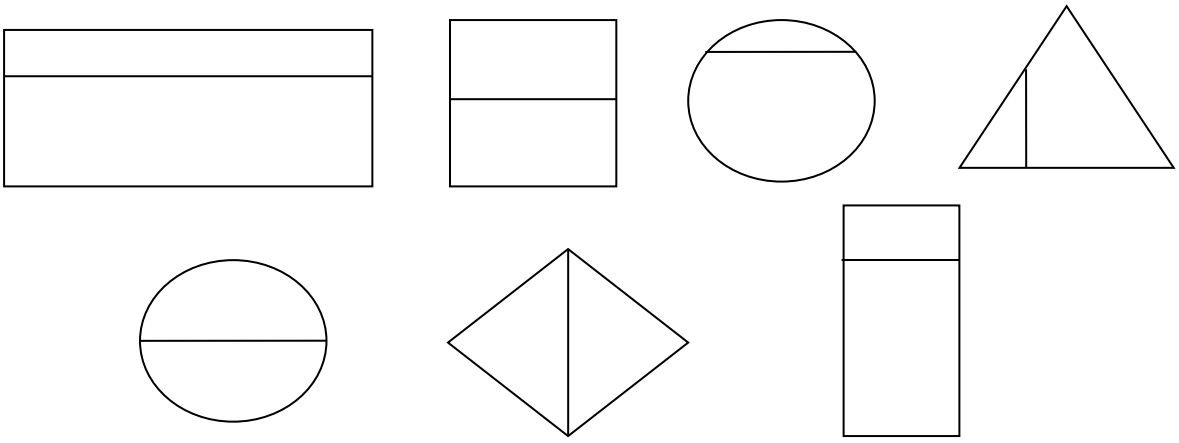